# Stage 0
# PROMPT sheet

## 0/1 Recognise numerals 1 to 5

| | | |
|---|---|---|
| 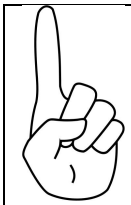 | 1 | 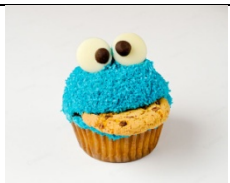 |
| 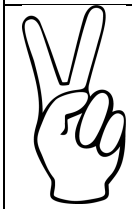 | 2 | 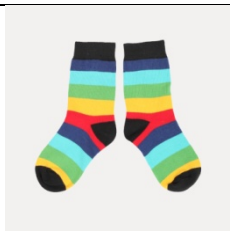 |
| 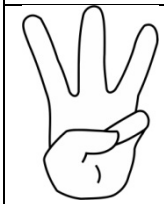 | 3 | 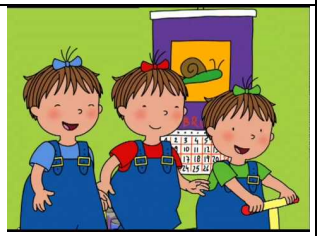 |
| 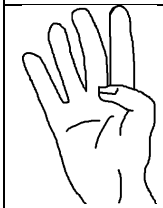 | 4 | 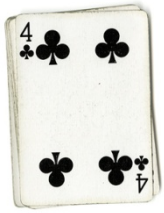 |
| 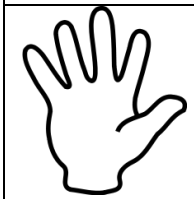 | 5 | 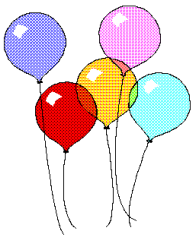 |

## 0/2 Counting objects

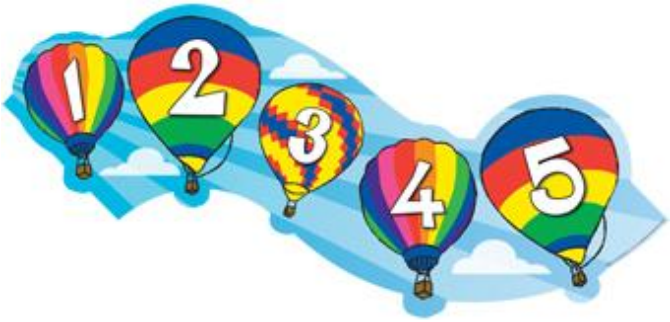

Say and touch the number as you count

## 0/3 Counting up to 10

| | | |
|---|---|---|
| 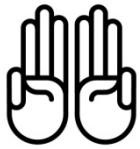 | 6 | 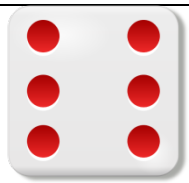 |
| 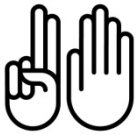 | 7 | 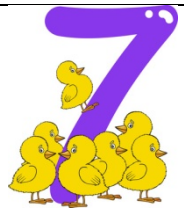 |
| 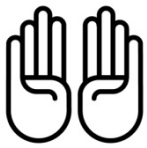 | 8 | 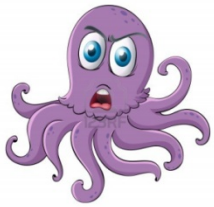 |
| 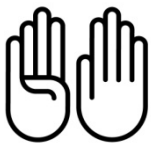 | 9 | 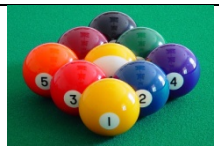 |
| 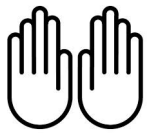 | 10 | 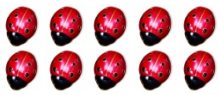 |

## 0/4 Count from a large group

Say the number as you count each object

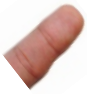

To select 6 from this group of children

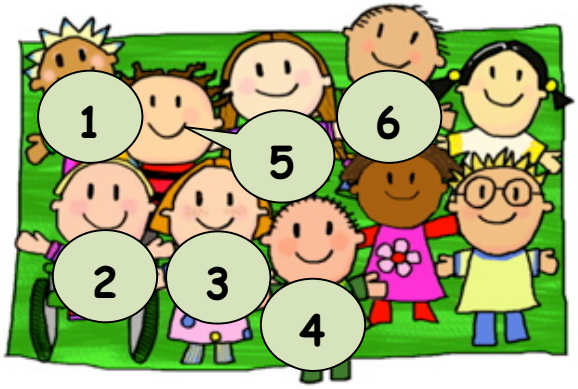

## 0/5 Select the numeral

Check!!

| | | | |
|---|---|---|---|
| 3 | 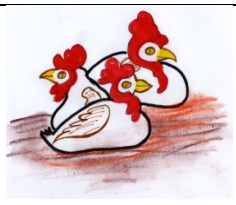 | 9 | 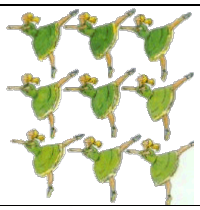 |
| 1 | 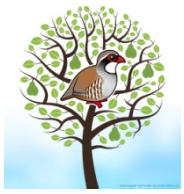 | 7 | 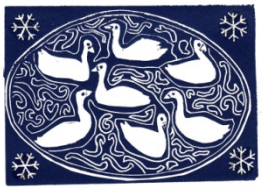 |
| 2 | 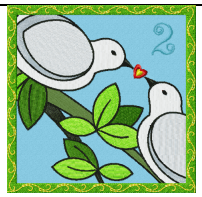 | 6 | 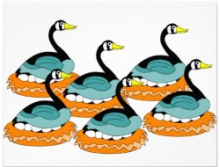 |
| 5 | 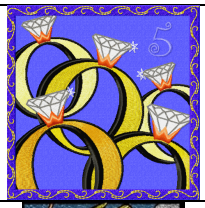 | 10 | 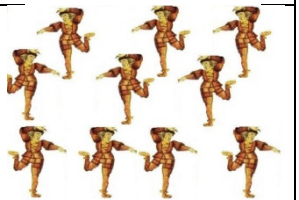 |
| 4 | 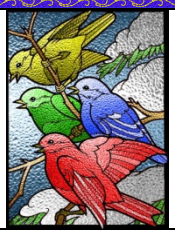 | 8 | 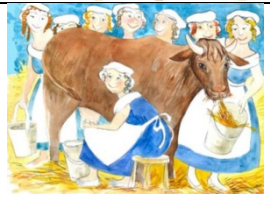 |

## 0/6 Count a number of objects

Say and count to find how many balls here

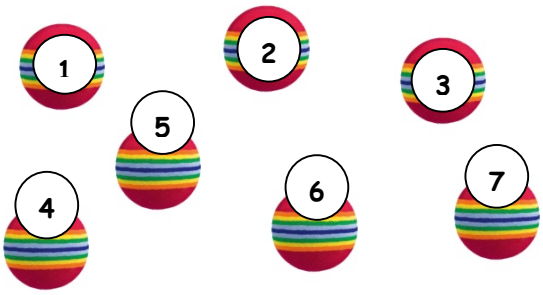


## 0/7 Estimate and check by counting

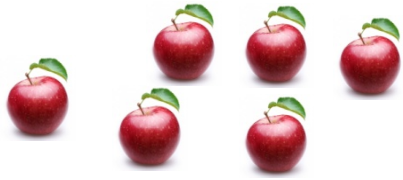

**I estimate there are 6 apples here.**

**Check by counting!**

## 0/8 More and fewer

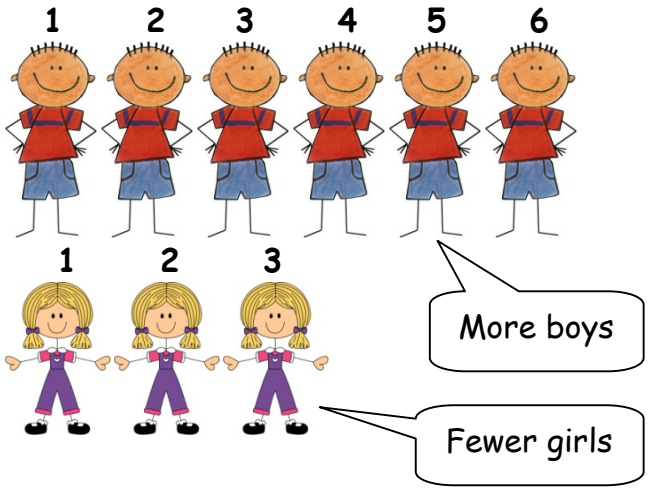


## 0/9 Total number in two groups

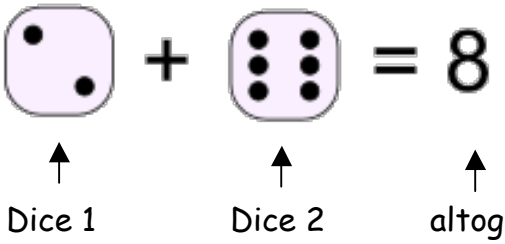


## 0/10 & 11 One more and one less

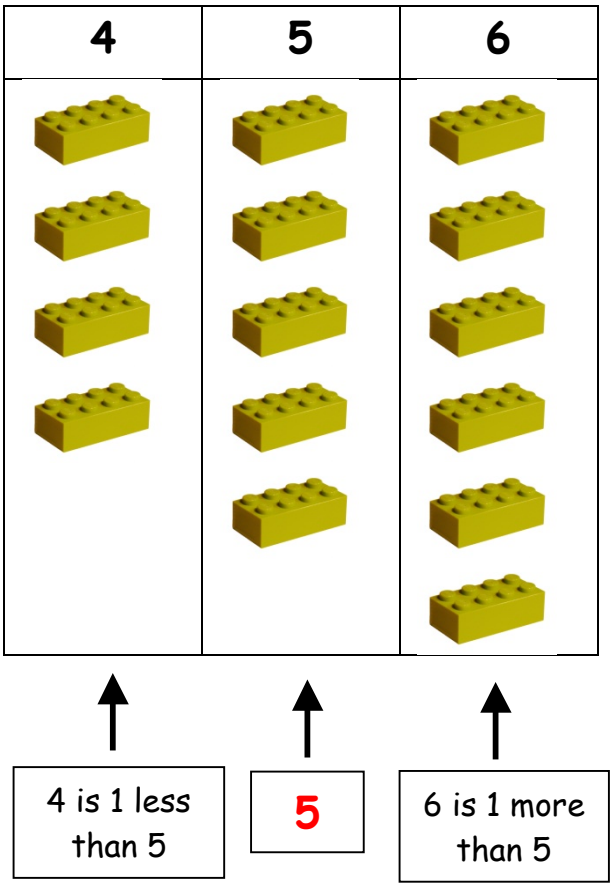

## 0/12 Positional language

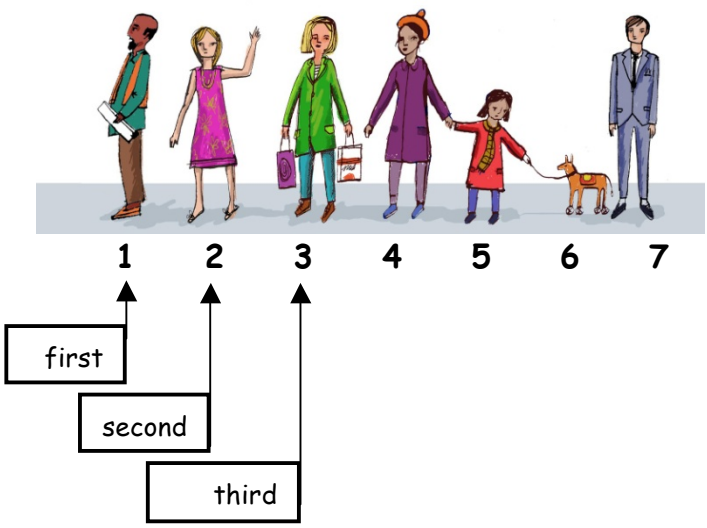


## 0/13 Shapes of everyday objects

- Tall and short / narrow and wide

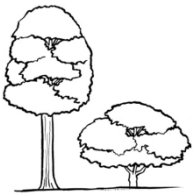

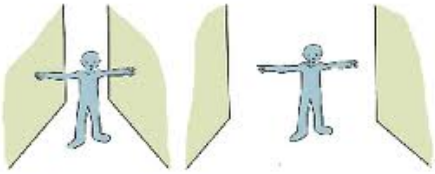

- Round shapes

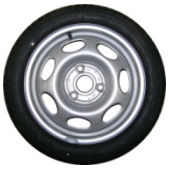

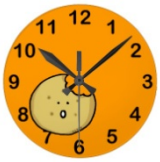

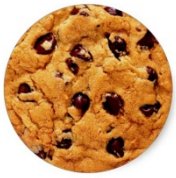

- Triangle shapes

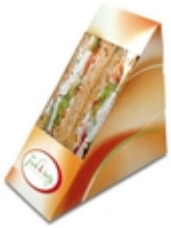

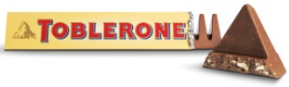


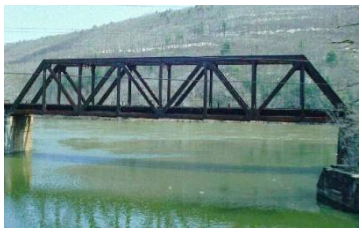

## 0/14 Names of 2D shapes (flat shapes)

| Name of shape | Example in everyday life |
|---|---|
| Triangle 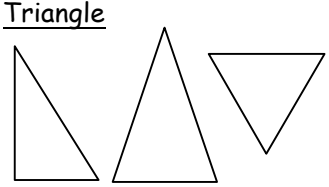 | 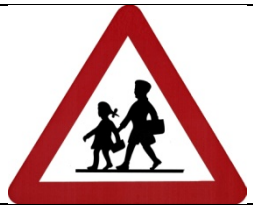 |
| Circle 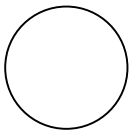 | 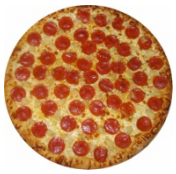 |
| Square 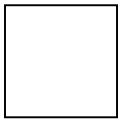 | 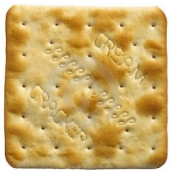 |
| Rectangle 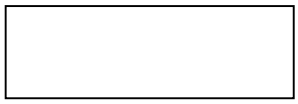 | 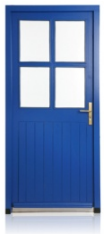 |

## 0/14 Names of 3D shapes (solid shapes)

| Name of shape | Example in everyday life |
|---|---|
| Cone 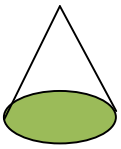 | 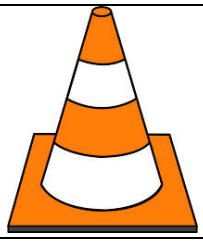 |
| Cube 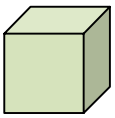 | 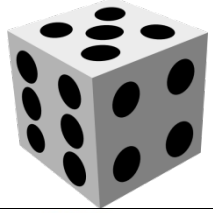 |
| Cuboid 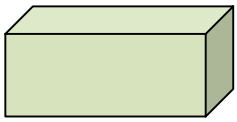 | 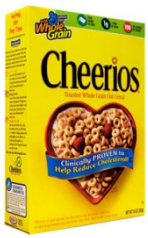  |
| Sphere 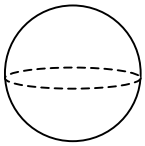 | 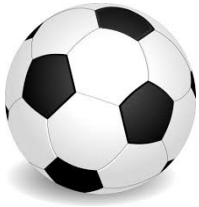 |
| Cylinder 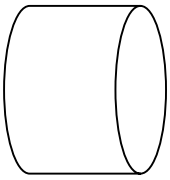 | 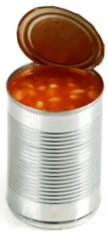 |
| Pyramid 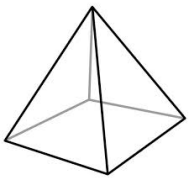 | 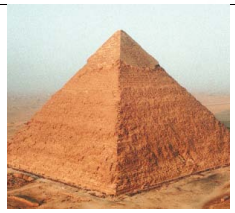 |

## 0/15 Relative position

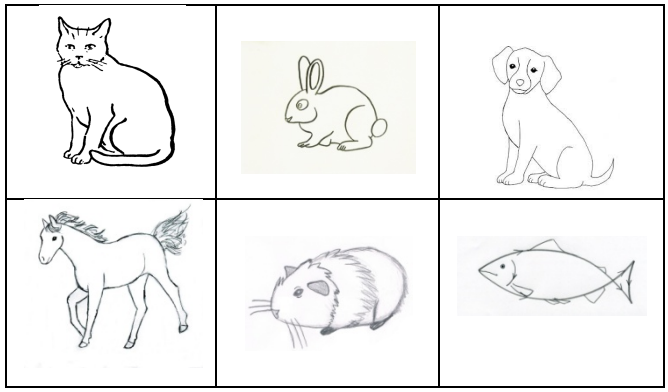

The rabbit is between the cat and dog.
The horse is left of the guinea pig.
The fish is below the dog.
The cat is above the horse.
The rabbit is to the right of the cat.

## 0/16 Order length

- Find the shortest – put it at the beginning
- Find the longest – put it at the end

Shortest

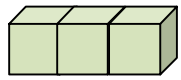

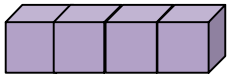

Longest

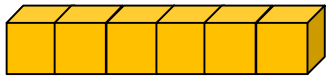

## 0/17 Order weight

- Find the lightest – put it at the beginning
- Find the heaviest – put it at the end

Lightest

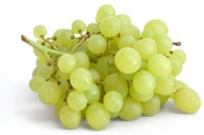

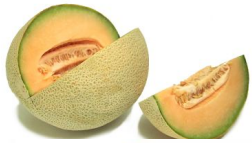

Heaviest

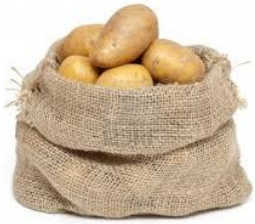

## 0/17 Order capacity (continued)

- Find the smallest capacity – put it at the beginning
- Find the largest capacity – put it at the end

Smallest capacity

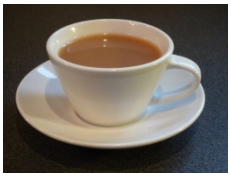

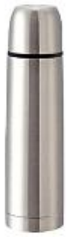

Largest capacity

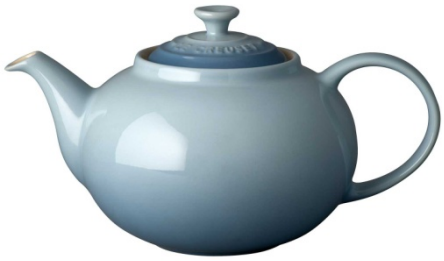

## 0/18 Everyday language related to time

- The months and seasons

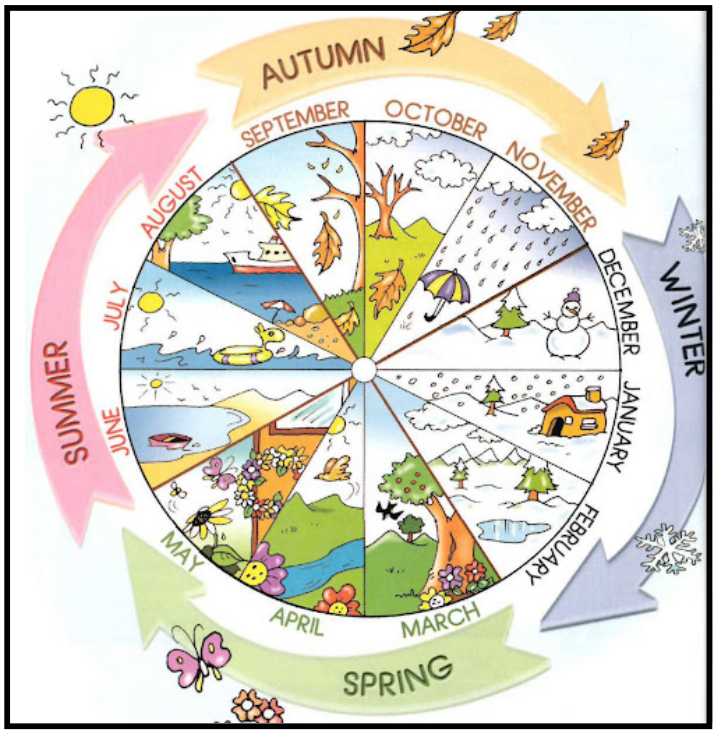


- The days of the week

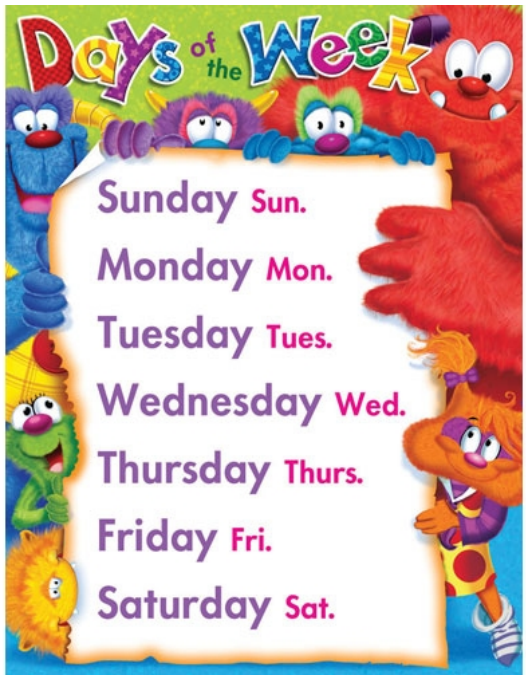


- Parts of a day

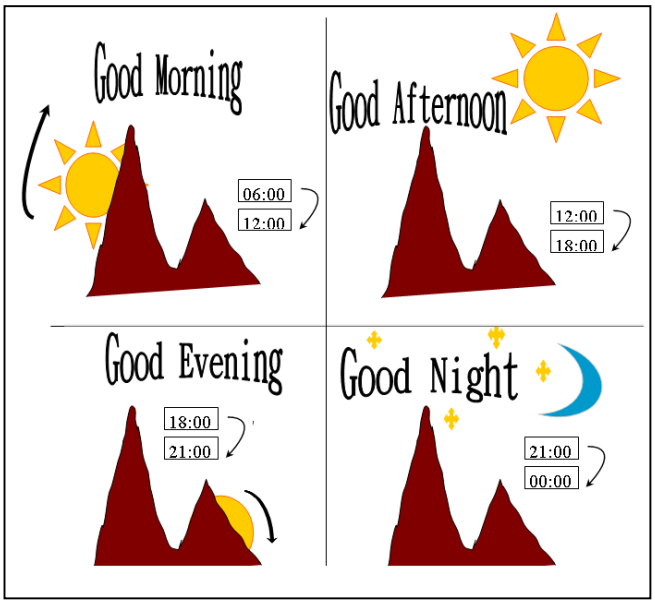

## 0/19 Everday language related to money

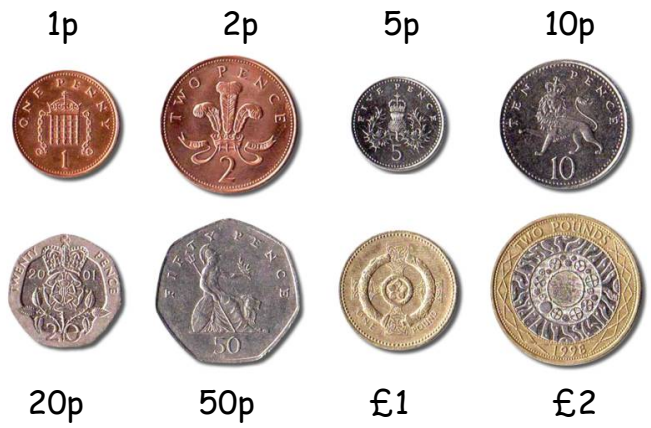

Our coins

## 0/20 Sequence familiar events

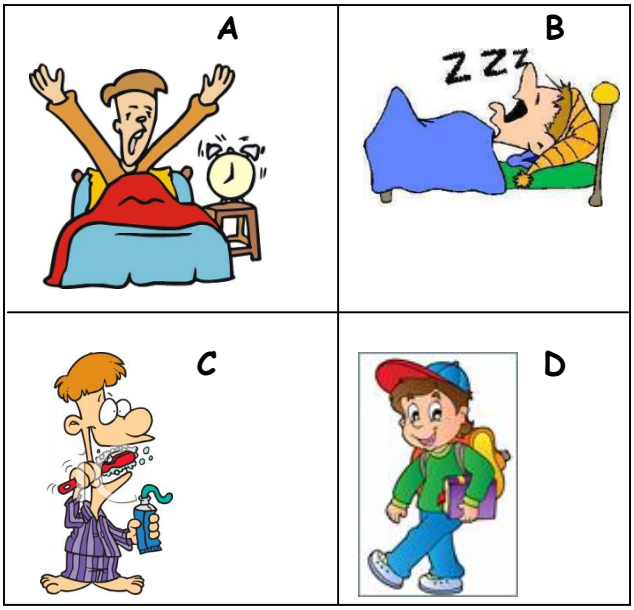


A – Get out of bed
C – Clean teeth
D – Go to school
B – Go to bed